Comparing Fractions

Name:

Determine which letter best compares the fractions shown.

1)

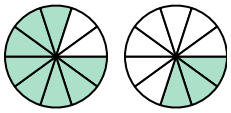

A. $\frac{8}{10} > \frac{3}{10}$

B. $\frac{8}{2} < \frac{3}{7}$

C. $\frac{2}{8} < \frac{7}{3}$

D. $\frac{8}{2} > \frac{3}{7}$

2)

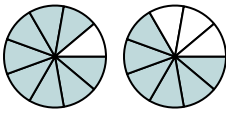

A. $\frac{9}{8} > \frac{9}{6}$

B. $\frac{1}{8} < \frac{3}{6}$

C. $\frac{1}{8} > \frac{3}{6}$

D. $\frac{8}{9} > \frac{6}{9}$

3)

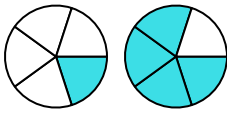

A. $\frac{1}{5} < \frac{4}{5}$

B. $\frac{1}{4} > \frac{4}{1}$

C. $\frac{4}{1} < \frac{1}{4}$

D. $\frac{1}{5} > \frac{4}{5}$

4)

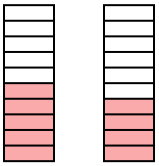

A. $\frac{10}{5} > \frac{10}{4}$

B. $\frac{5}{5} < \frac{6}{4}$

C. $\frac{5}{10} > \frac{4}{10}$

D. $\frac{5}{5} > \frac{4}{6}$

5)

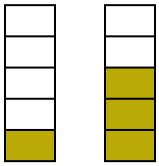

A. $\frac{1}{4} > \frac{3}{2}$

B. $\frac{1}{5} < \frac{3}{5}$

C. $\frac{4}{1} > \frac{2}{3}$

D. $\frac{4}{1} < \frac{2}{3}$

6)

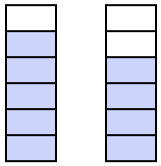

A. $\frac{5}{6} < \frac{4}{6}$

B. $\frac{1}{5} < \frac{2}{4}$

C. $\frac{1}{5} > \frac{2}{4}$

D. $\frac{5}{6} > \frac{4}{6}$

7)

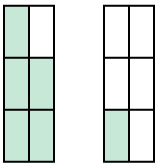

A. $\frac{5}{1} > \frac{1}{5}$

B. $\frac{1}{5} < \frac{5}{1}$

C. $\frac{5}{1} < \frac{1}{5}$

D. $\frac{5}{6} > \frac{1}{6}$

8)

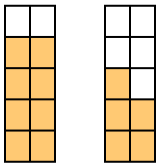

A. $\frac{2}{8} < \frac{5}{5}$

B. $\frac{2}{8} > \frac{5}{5}$

C. $\frac{8}{2} < \frac{5}{5}$

D. $\frac{8}{10} > \frac{5}{10}$

9)

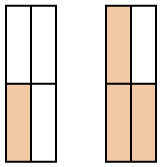

A. $\frac{3}{1} < \frac{1}{3}$

B. $\frac{1}{3} < \frac{3}{1}$

C. $\frac{1}{4} > \frac{3}{4}$

D. $\frac{1}{4} < \frac{3}{4}$

Answers

1. _____
2. _____
3. _____
4. _____
5. _____
6. _____
7. _____
8. _____
9. _____

1-9	89	78	67	56	44	33	22	11	0

Determine which letter best compares the fractions shown.

1)

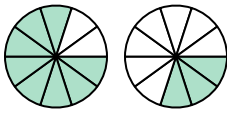

A. $\frac{8}{10} > \frac{3}{10}$

B. $\frac{8}{2} < \frac{3}{7}$

C. $\frac{2}{8} < \frac{7}{3}$

D. $\frac{8}{2} > \frac{3}{7}$

2)

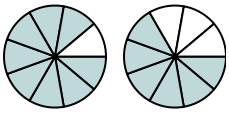

A. $\frac{9}{8} > \frac{9}{6}$

B. $\frac{1}{8} < \frac{3}{6}$

C. $\frac{1}{8} > \frac{3}{6}$

D. $\frac{8}{9} > \frac{6}{9}$

3)

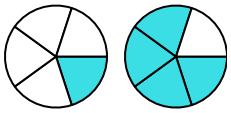

A. $\frac{1}{5} < \frac{4}{5}$

B. $\frac{1}{4} > \frac{4}{1}$

C. $\frac{4}{1} < \frac{1}{4}$

D. $\frac{1}{5} > \frac{4}{5}$

4)

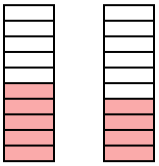

A. $\frac{10}{5} > \frac{10}{4}$

B. $\frac{5}{5} < \frac{6}{4}$

C. $\frac{5}{10} > \frac{4}{10}$

D. $\frac{5}{5} > \frac{4}{6}$

5)

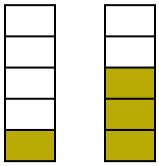

A. $\frac{1}{4} > \frac{3}{2}$

B. $\frac{1}{5} < \frac{3}{5}$

C. $\frac{4}{1} > \frac{2}{3}$

D. $\frac{4}{1} < \frac{2}{3}$

6)

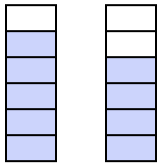

A. $\frac{5}{6} < \frac{4}{6}$

B. $\frac{1}{5} < \frac{2}{4}$

C. $\frac{1}{5} > \frac{2}{4}$

D. $\frac{5}{6} > \frac{4}{6}$

7)

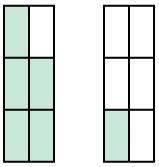

A. $\frac{5}{1} > \frac{1}{5}$

B. $\frac{1}{5} < \frac{5}{1}$

C. $\frac{5}{1} < \frac{1}{5}$

D. $\frac{5}{6} > \frac{1}{6}$

8)

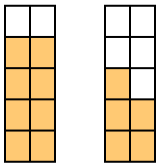

A. $\frac{2}{8} < \frac{5}{5}$

B. $\frac{2}{8} > \frac{5}{5}$

C. $\frac{8}{2} < \frac{5}{5}$

D. $\frac{8}{10} > \frac{5}{10}$

9)

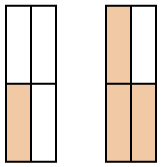

A. $\frac{3}{1} < \frac{1}{3}$

B. $\frac{1}{3} < \frac{3}{1}$

C. $\frac{1}{4} > \frac{3}{4}$

D. $\frac{1}{4} < \frac{3}{4}$

Answers

1. A
2. D
3. A
4. C
5. B
6. D
7. D
8. D
9. D

1-9	89	78	67	56	44	33	22	11	0